

ESCOLA: _____

NOME: _____











DATA: ____/____/____



SEGUNDA TERÇA QUARTA QUINTA SEXTA

Trabalhando com as adições

- Coloque o número que adicionado à quantidade do círculo será o resultado do retângulo.



ESCOLA: _____

NOME: _____

DATA: ____/____/____

SEGUNDA TERÇA QUARTA QUINTA SEXTA



Trabalhando com as subtrações

- Coloque o número que subtraído do anterior terá como resultado o número do retângulo acima.

